Lesson 11

EXERCISE 1

Put a tick beside the word "Line" if the note is on a line.
Put a tick beside the word "Space" if the note is on a space.

1

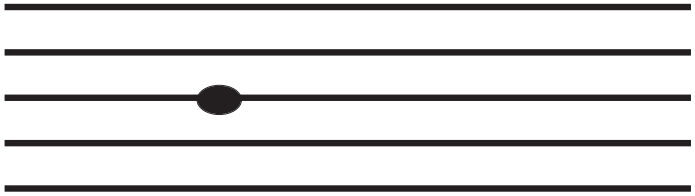

LINE ☐

SPACE ☐

2

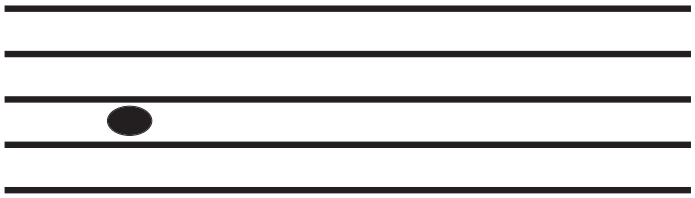

LINE ☐

SPACE ☐

3

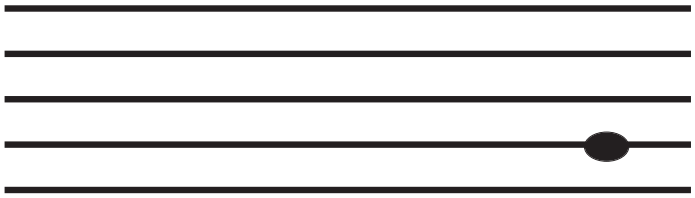

LINE ☐

SPACE ☐

4

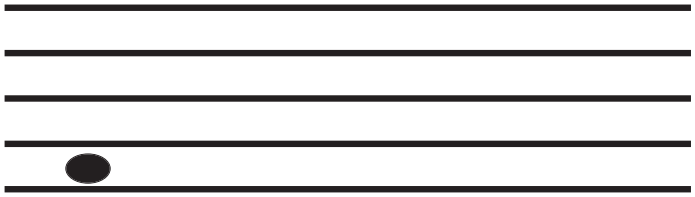

LINE ☐

SPACE ☐

5

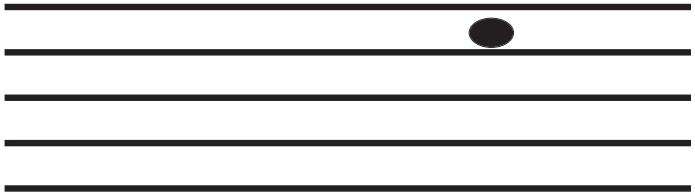

LINE ☐

SPACE ☐

EXERCISE 2

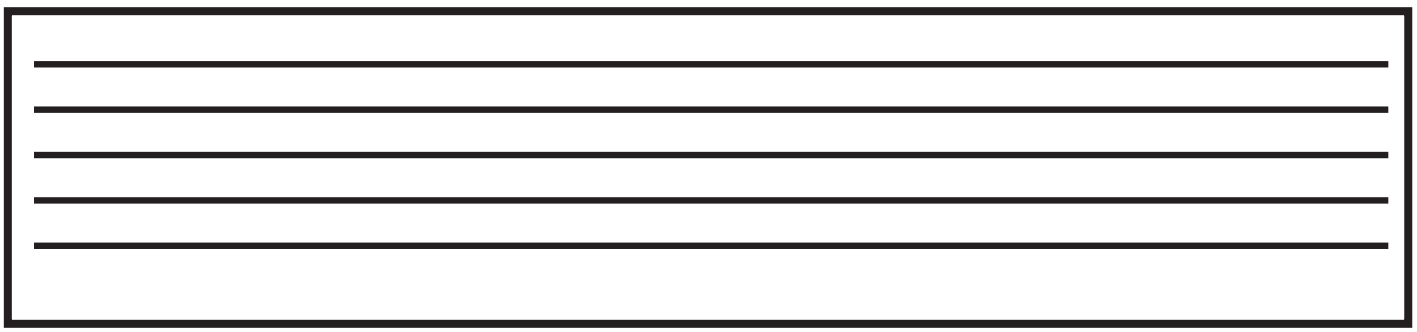

Please draw 5 notes on this staff and place each note on a line.

EXERCISE 3

Please draw 5 notes on this staff and place each note in a space.

EXERCISE 4

Please draw 5 notes on the ledger lines which are above and below the staff.

EXERCISE 5

Practice drawing the treble clef.

EXERCISE 6

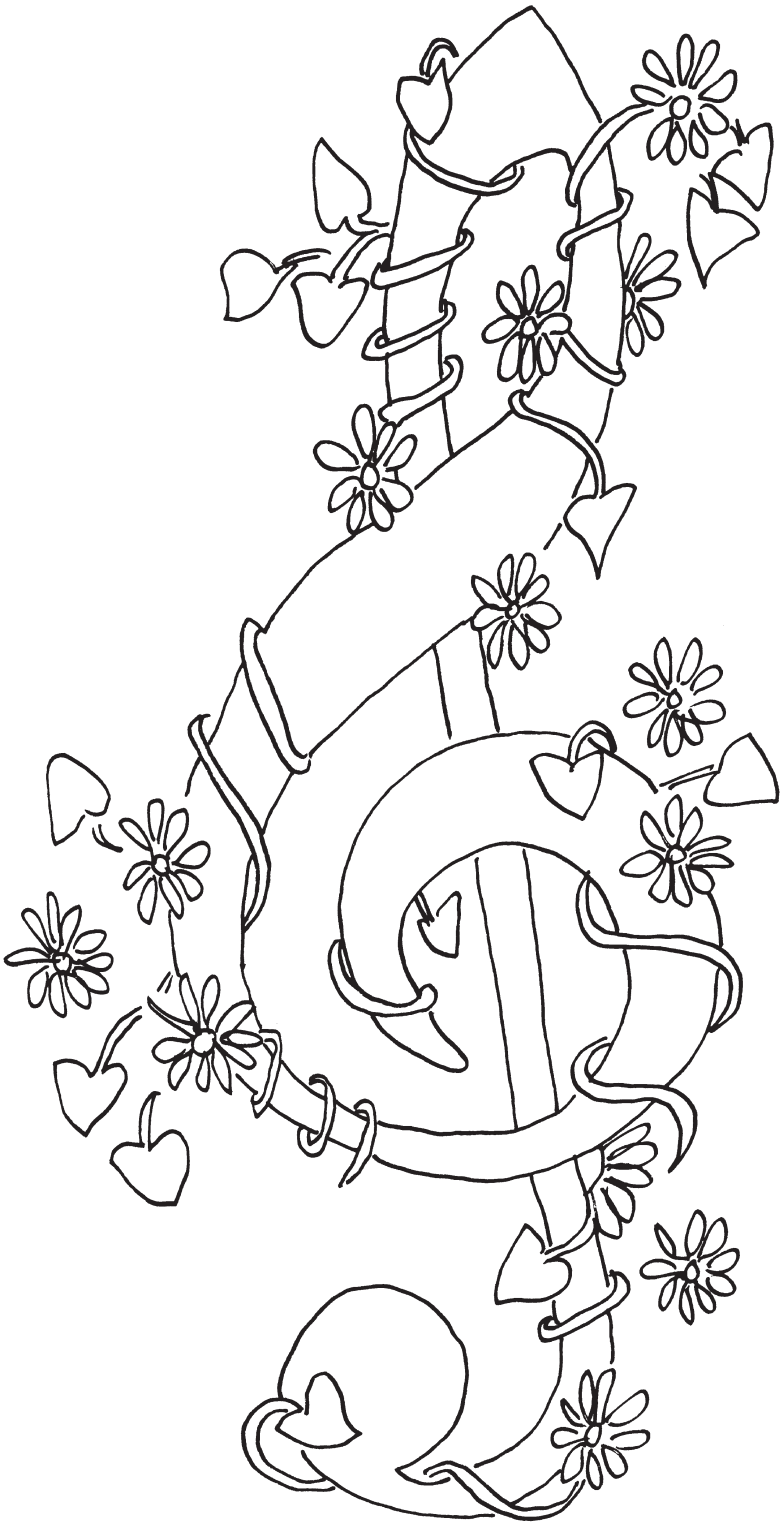

Colour the picture of the treble clef.

SCORE / OBSERVATION: